Beregn areal af trapezer (3)

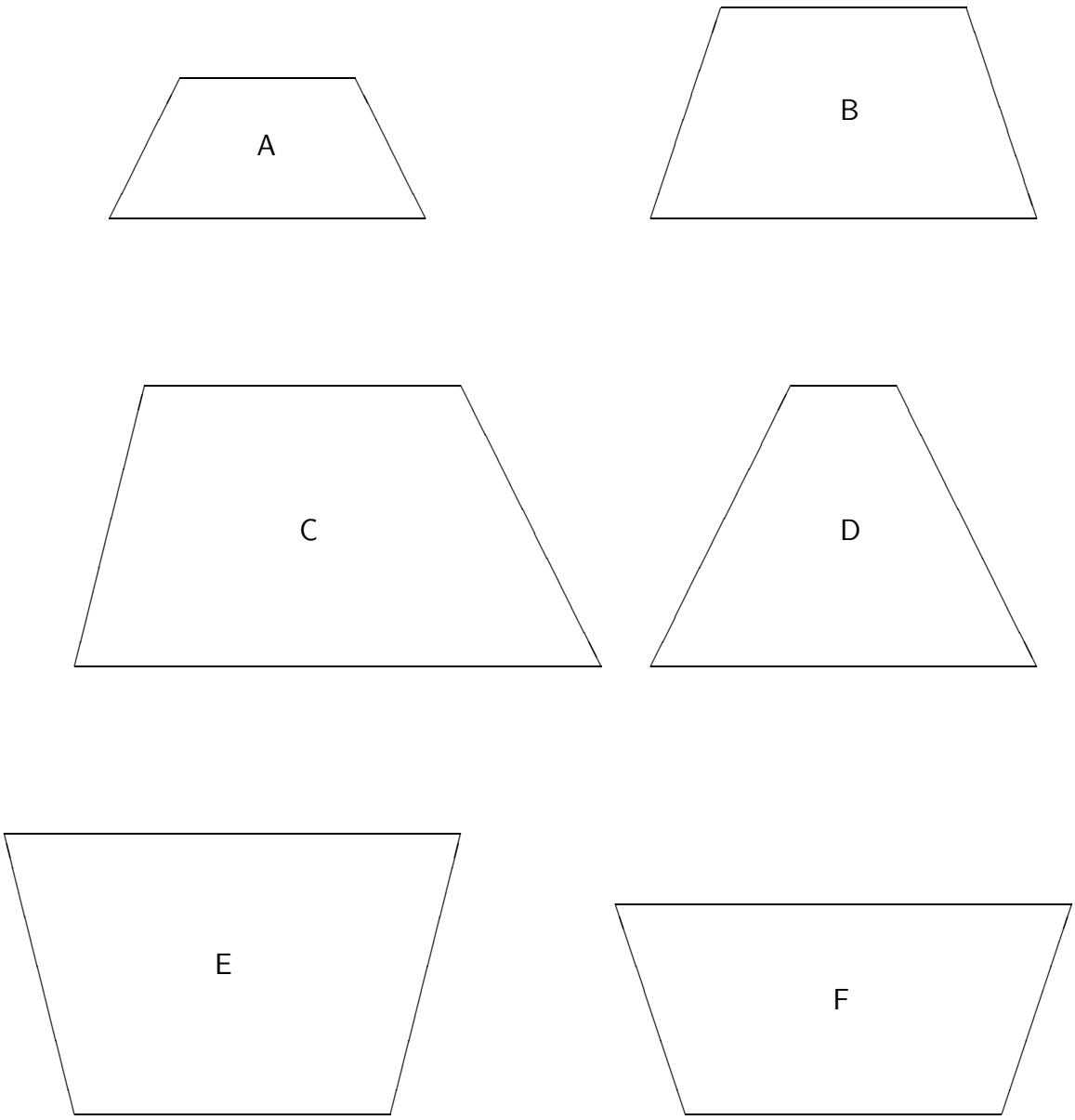

Mål figuren og beregn arealet

	A	B	C	D	E	F
a						
b						
Højde						
Areal i cm^2						

Copyright © 2004 www.matematikbogen.dk